# Laboratory Exercise 1

Switches, Lights, and Multiplexers

The purpose of this exercise is to learn how to connect simple input and output devices to an FPGA chip and implement a circuit that uses these devices. We will use the switches $SW_{17-0}$ on the DE2 board as inputs to the circuit. We will use light emitting diodes (LEDs) and 7-segment displays as output devices.

**Part I**

The DE2 board provides 18 toggle switches, called $SW_{17-0}$, that can be used as inputs to a circuit, and 18 red lights, called $LEDR_{17-0}$, that can be used to display output values. Figure 1 shows a simple VHDL entity that uses these switches and shows their states on the LEDs. Since there are 18 switches and lights it is convenient to represent them as arrays in the VHDL code, as shown. We have used a single assignment statement for all 18 *LEDR* outputs, which is equivalent to the individual assignments

```
LEDR(17) <= SW(17);
LEDR(16) <= SW(16);
...
LEDR(0) <= SW(0);
```

The DE2 board has hardwired connections between its FPGA chip and the switches and lights. To use $SW_{17-0}$ and $LEDR_{17-0}$ it is necessary to include in your Quartus II project the correct pin assignments, which are given in the *DE2 User Manual*. For example, the manual specifies that $SW_0$ is connected to the FPGA pin *N25* and $LEDR_0$ is connected to pin *AE23*. A good way to make the required pin assignments is to import into the Quartus II software the file called *DE2_pin_assignments.csv*, which is provided on the *DE2 System CD* and in the University Program section of Altera's web site. The procedure for making pin assignments is described in the tutorial *Quartus II Introduction using VHDL Design*, which is also available from Altera.

It is important to realize that the pin assignments in the *DE2_pin_assignments.csv* file are useful only if the pin names given in the file are exactly the same as the port names used in your VHDL entity. The file uses the names *SW*[0] ... *SW*[17] and *LEDR*[0] ... *LEDR*[17] for the switches and lights, which is the reason we used these names in Figure 1 (note that the Quartus II software uses [ ] square brackets for array elements, while the VHDL syntax uses ( ) round brackets).

```
LIBRARY ieee;
USE ieee.std_logic_1164.all;

- - Simple module that connects the SW switches to the LEDR lights
ENTITY part1 IS
   PORT ( SW    : IN     STD_LOGIC_VECTOR(17 DOWNTO 0);
          LEDR  : OUT    STD_LOGIC_VECTOR(17 DOWNTO 0)); - - red LEDs
END part1;

ARCHITECTURE Behavior OF part1 IS
BEGIN
   LEDR <= SW;
END Behavior
```

Figure 1. VHDL code that uses the DE2 board switches and lights.

Perform the following steps to implement a circuit corresponding to the code in Figure 1 on the DE2 board.

1. Create a new Quartus II project for your circuit. Select Cyclone II EP2C35F672C6 as the target chip, which is the FPGA chip on the Altera DE2 board.
2. Create a VHDL entity for the code in Figure 1 and include it in your project.
3. Include in your project the required pin assignments for the DE2 board, as discussed above. Compile the project.
4. Download the compiled circuit into the FPGA chip. Test the functionality of the circuit by toggling the switches and observing the LEDs.

**Part II**

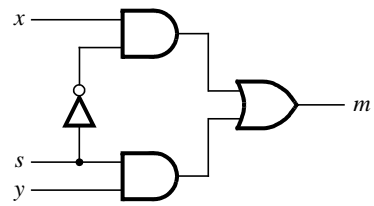

Figure 2$a$ shows a sum-of-products circuit that implements a 2-to-1 *multiplexer* with a select input $s$. If $s = 0$ the multiplexer's output $m$ is equal to the input $x$, and if $s = 1$ the output is equal to $y$. Part $b$ of the figure gives a truth table for this multiplexer, and part $c$ shows its circuit symbol.

a) Circuit

| $s$ | $m$ |
|---|---|
| 0 | $x$ |
| 1 | $y$ |

b) Truth table

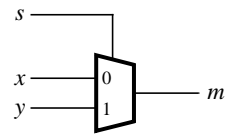


c) Symbol

Figure 2. A 2-to-1 multiplexer.

The multiplexer can be described by the following VHDL statement:

m <= (NOT (s) AND x) OR (s AND y);

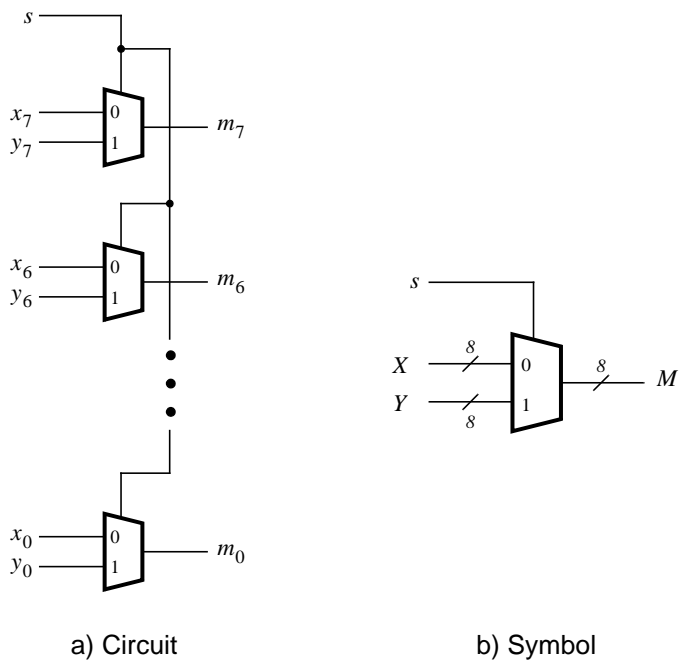

Figure 3. An eight-bit wide 2-to-1 multiplexer.

You are to write a VHDL entity that includes eight assignment statements like the one shown above to describe the circuit given in Figure 3$a$. This circuit has two eight-bit inputs, $X$ and $Y$, and produces the eight-bit output $M$. If $s = 0$ then $M = X$, while if $s = 1$ then $M = Y$. We refer to this circuit as an eight-bit wide 2-to-1 multiplexer. It has the circuit symbol shown in Figure 3$b$, in which $X$, $Y$, and $M$ are depicted as eight-bit wires. Perform the steps shown below.

1. Create a new Quartus II project for your circuit.
2. Include your VHDL file for the eight-bit wide 2-to-1 multiplexer in your project. Use switch $SW_{17}$ on the DE2 board as the $s$ input, switches $SW_{7-0}$ as the $X$ input and $SW_{15-8}$ as the $Y$ input. Connect the *SW* switches to the red lights *LEDR* and connect the output $M$ to the green lights $LEDG_{7-0}$.
3. Include in your project the required pin assignments for the DE2 board. As discussed in Part I, these assignments ensure that the input ports of your VHDL code will use the pins on the Cyclone II FPGA that are connected to the *SW* switches, and the output ports of your VHDL code will use the FPGA pins connected to the *LEDR* and *LEDG* lights.
4. Compile the project.
5. Download the compiled circuit into the FPGA chip. Test the functionality of the eight-bit wide 2-to-1 multiplexer by toggling the switches and observing the LEDs.

**Part III**

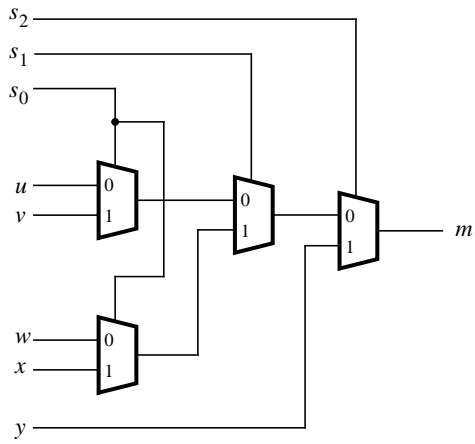

In Figure 2 we showed a 2-to-1 multiplexer that selects between the two inputs $x$ and $y$. For this part consider a circuit in which the output $m$ has to be selected from five inputs $u$, $v$, $w$, $x$, and $y$. Part $a$ of Figure 4 shows how we can build the required 5-to-1 multiplexer by using four 2-to-1 multiplexers. The circuit uses a 3-bit select input $s_2s_1s_0$ and implements the truth table shown in Figure 4$b$. A circuit symbol for this multiplexer is given in part $c$ of the figure.

Recall from Figure 3 that an eight-bit wide 2-to-1 multiplexer can be built by using eight instances of a 2-to-1 multiplexer. Figure 5 applies this concept to define a three-bit wide 5-to-1 multiplexer. It contains three instances of the circuit in Figure 4$a$.

a) Circuit

| $s_2$ | $s_1$ | $s_0$ | $m$ |
|---|---|---|---|
| 0 | 0 | 0 | $u$ |
| 0 | 0 | 1 | $v$ |
| 0 | 1 | 0 | $w$ |
| 0 | 1 | 1 | $x$ |
| 1 | 0 | 0 | $y$ |
| 1 | 0 | 1 | $y$ |
| 1 | 1 | 0 | $y$ |
| 1 | 1 | 1 | $y$ |

b) Truth table

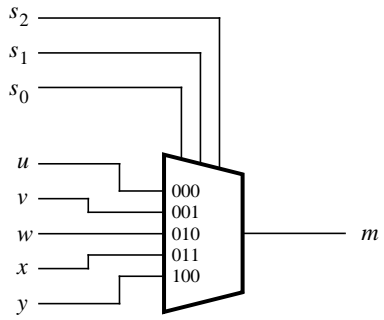


c) Symbol

Figure 4. A 5-to-1 multiplexer.

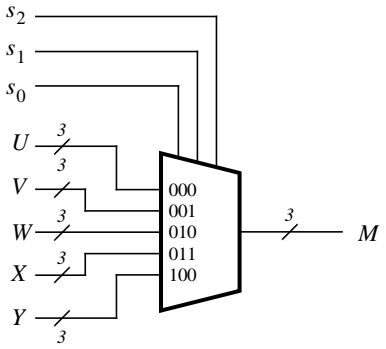


Figure 5. A three-bit wide 5-to-1 multiplexer.

Perform the following steps to implement the three-bit wide 5-to-1 multiplexer.

1. Create a new Quartus II project for your circuit.
2. Create a VHDL entity for the three-bit wide 5-to-1 multiplexer. Connect its select inputs to switches $SW_{17-15}$, and use the remaining 15 switches $SW_{14-0}$ to provide the five 3-bit inputs $U$ to $Y$. Connect the *SW* switches to the red lights *LEDR* and connect the output $M$ to the green lights $LEDG_{2-0}$.
3. Include in your project the required pin assignments for the DE2 board. Compile the project.
4. Download the compiled circuit into the FPGA chip. Test the functionality of the three-bit wide 5-to-1 multiplexer by toggling the switches and observing the LEDs. Ensure that each of the inputs $U$ to $Y$ can be properly selected as the output $M$.

**Part IV**

Figure 6 shows a *7-segment* decoder module that has the three-bit input $c_2c_1c_0$. This decoder produces seven outputs that are used to display a character on a 7-segment display. Table 1 lists the characters that should be displayed for each valuation of $c_2c_1c_0$. To keep the design simple, only four characters are included in the table (plus the 'blank' character, which is selected for codes $100 - 111$).

The seven segments in the display are identified by the indices 0 to 6 shown in the figure. Each segment is illuminated by driving it to the logic value 0. You are to write a VHDL entity that implements logic functions that represent circuits needed to activate each of the seven segments. Use only simple VHDL assignment statements in your code to specify each logic function using a Boolean expression.

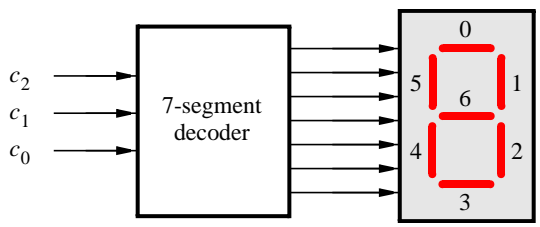


Figure 6. A 7-segment decoder.

| $c_2c_1c_0$ | Character |
|---|---|
| 000 | H |
| 001 | E |
| 010 | L |
| 011 | O |
| 100 | |
| 101 | |
| 110 | |
| 111 | |

Table 1. Character codes.

Perform the following steps:

1. Create a new Quartus II project for your circuit.

2. Create a VHDL entity for the 7-segment decoder. Connect the $c_2c_1c_0$ inputs to switches $SW_{2-0}$, and connect the outputs of the decoder to the *HEX0* display on the DE2 board. The segments in this display are called $HEX0_0$, $HEX0_1$, . . ., $HEX0_6$, corresponding to Figure 6. You should declare the 7-bit port

   HEX0 : OUT STD_LOGIC_VECTOR(0 TO 6);

   in your VHDL code so that the names of these outputs match the corresponding names in the *DE2 User Manual* and the *DE2_pin_assignments.csv* file.

3. After making the required DE2 board pin assignments, compile the project.

4. Download the compiled circuit into the FPGA chip. Test the functionality of the circuit by toggling the $SW_{2-0}$ switches and observing the 7-segment display.

**Part V**

Consider the circuit shown in Figure 7. It uses a three-bit wide 5-to-1 multiplexer to enable the selection of five characters that are displayed on a 7-segment display. Using the 7-segment decoder from Part IV this circuit can display any of the characters H, E, L, O, and 'blank'. The character codes are set according to Table 1 by using the switches $SW_{14-0}$, and a specific character is selected for display by setting the switches $SW_{17-15}$.

An outline of the VHDL code that represents this circuit is provided in Figure 8. Note that we have used the circuits from Parts III and IV as subcircuits in this code. You are to extend the code in Figure 8 so that it uses five 7-segment displays rather than just one. You will need to use five instances of each of the subcircuits. The purpose of your circuit is to display any word on the five displays that is composed of the characters in Table 1, and be able to rotate this word in a circular fashion across the displays when the switches $SW_{17-15}$ are toggled. As an example, if the displayed word is HELLO, then your circuit should produce the output patterns illustrated in Table 2.

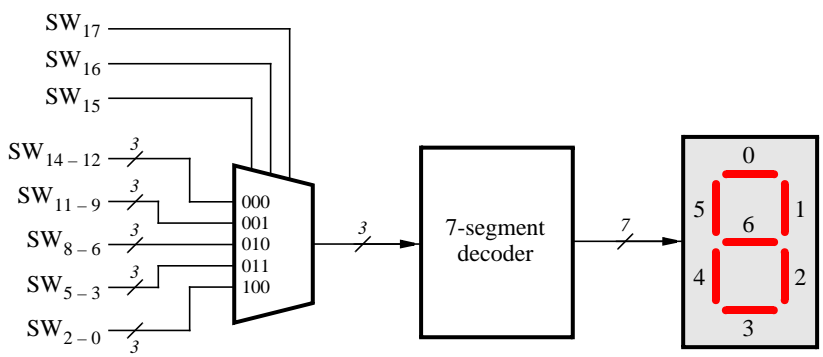


Figure 7. A circuit that can select and display one of five characters.

```
LIBRARY ieee;
USE ieee.std_logic_1164.all;

ENTITY part5 IS
   PORT ( SW     : IN      STD_LOGIC_VECTOR(17 DOWNTO 0);
          HEX0   : OUT     STD_LOGIC_VECTOR(0 TO 6));
END part5;

ARCHITECTURE Behavior OF part5 IS
   COMPONENT mux_3bit_5to1
      PORT ( S, U, V, W, X, Y     : IN      STD_LOGIC_VECTOR(2 DOWNTO 0);
             M                    : OUT     STD_LOGIC_VECTOR(2 DOWNTO 0));
   END COMPONENT;
   COMPONENT char_7seg
      PORT ( C          : IN      STD_LOGIC_VECTOR(2 DOWNTO 0);
             Display    : OUT     STD_LOGIC_VECTOR(0 TO 6));
   END COMPONENT;
   SIGNAL M : STD_LOGIC_VECTOR(2 DOWNTO 0);
BEGIN
   M0: mux_3bit_5to1 PORT MAP (SW(17 DOWNTO 15), SW(14 DOWNTO 12), SW(11 DOWNTO 9),
      SW(8 DOWNTO 6), SW(5 DOWNTO 3), SW(2 DOWNTO 0), M);
   H0: char_7seg PORT MAP (M, HEX0);
END Behavior;

LIBRARY ieee;
USE ieee.std_logic_1164.all;

- - implements a 3-bit wide 5-to-1 multiplexer
ENTITY mux_3bit_5to1 IS
   PORT ( S, U, V, W, X, Y     : IN      STD_LOGIC_VECTOR(2 DOWNTO 0);
          M                    : OUT     STD_LOGIC_VECTOR(2 DOWNTO 0));
END mux_3bit_5to1;

ARCHITECTURE Behavior OF mux_3bit_5to1 IS

   . . . code not shown

END Behavior;

LIBRARY ieee;
USE ieee.std_logic_1164.all;

ENTITY char_7seg IS
   PORT ( C          : IN      STD_LOGIC_VECTOR(2 DOWNTO 0);
          Display    : OUT     STD_LOGIC_VECTOR(0 TO 6));
END char_7seg;

ARCHITECTURE Behavior OF char_7seg IS

   . . . code not shown

END Behavior;
```

Figure 8. VHDL code for the circuit in Figure 7.

| $SW_{17}$ $SW_{16}$ $SW_{15}$ | Character pattern | | | | |
|---|---|---|---|---|---|
| 000 | H | E | L | L | O |
| 001 | E | L | L | O | H |
| 010 | L | L | O | H | E |
| 011 | L | O | H | E | L |
| 100 | O | H | E | L | L |

Table 2. Rotating the word HELLO on five displays.

Perform the following steps.

1. Create a new Quartus II project for your circuit.
2. Include your VHDL entity in the Quartus II project. Connect the switches $SW_{17-15}$ to the select inputs of each of the five instances of the three-bit wide 5-to-1 multiplexers. Also connect $SW_{14-0}$ to each instance of the multiplexers as required to produce the patterns of characters shown in Table 2. Connect the outputs of the five multiplexers to the 7-segment displays *HEX4*, *HEX3*, *HEX2*, *HEX1*, and *HEX0*.
3. Include the required pin assignments for the DE2 board for all switches, LEDs, and 7-segment displays. Compile the project.
4. Download the compiled circuit into the FPGA chip. Test the functionality of the circuit by setting the proper character codes on the switches $SW_{14-0}$ and then toggling $SW_{17-15}$ to observe the rotation of the characters.

**Part VI**

Extend your design from Part V so that is uses all eight 7-segment displays on the DE2 board. Your circuit should be able to display words with five (or fewer) characters on the eight displays, and rotate the displayed word when the switches $SW_{17-15}$ are toggled. If the displayed word is HELLO, then your circuit should produce the patterns shown in Table 3.

| $SW_{17}$ $SW_{16}$ $SW_{15}$ | Character pattern | | | | | | | |
|---|---|---|---|---|---|---|---|---|
| 000 | | | | H | E | L | L | O |
| 001 | | | H | E | L | L | O | |
| 010 | | H | E | L | L | O | | |
| 011 | H | E | L | L | O | | | |
| 100 | E | L | L | O | | | | H |
| 101 | L | L | O | | | | H | E |
| 110 | L | O | | | | H | E | L |
| 111 | O | | | | H | E | L | L |

Table 3. Rotating the word HELLO on eight displays.

Perform the following steps:

1. Create a new Quartus II project for your circuit and select as the target chip the Cyclone II EP2C35F672C6.

2. Include your VHDL entity in the Quartus II project. Connect the switches $SW_{17-15}$ to the select inputs of each instance of the multiplexers in your circuit. Also connect $SW_{14-0}$ to each instance of the multiplexers as required to produce the patterns of characters shown in Table 3. (Hint: for some inputs of the multiplexers you will want to select the 'blank' character.) Connect the outputs of your multiplexers to the 7-segment displays *HEX7*, . . ., *HEX0*.

3. Include the required pin assignments for the DE2 board for all switches, LEDs, and 7-segment displays. Compile the project.

4. Download the compiled circuit into the FPGA chip. Test the functionality of the circuit by setting the proper character codes on the switches $\mathrm{SW}_{14-0}$ and then toggling $SW_{17-15}$ to observe the rotation of the characters.

Copyright ©2006 Altera Corporation.